9

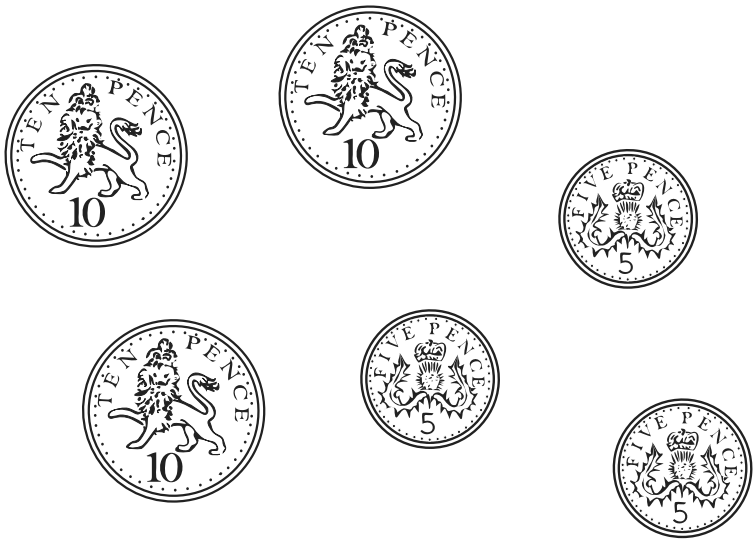

The mass of a 10p coin is 6.5g.

The mass of a 5p coin is half the mass of a 10p coin.

What is the mass of these six coins **altogether**?

Show your method

g

2 marks

10

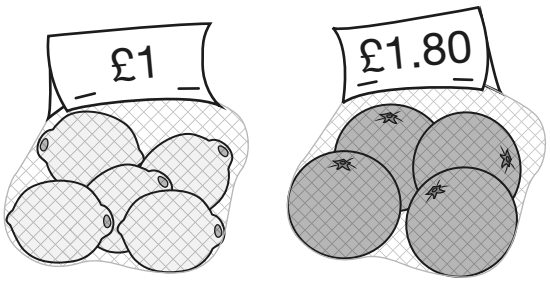

A bag of 5 lemons costs £1

A bag of 4 oranges costs £1.80

How much **more** does one orange cost than one lemon?

Show your method

2 marks

S 0 0 0 7 0 A 1 2 2 4

11 Write the four missing digits to make this **addition** correct.

		6		8
+	3		9	
	9	0	1	9

2 marks